1 When limestone is heated it forms lime (calcium oxide) and carbon dioxide.

$$CaCO_3(s) \rightarrow CaO(s) + CO_2(g)$$

Which statement is **not** correct?

A Carbon dioxide is a greenhouse gas which may contribute to climate change.

B Slaked lime is used to neutralise industrial waste.

C The lime can be used to treat alkaline soil.

D This reaction is an example of thermal decomposition.

2 Lime (calcium oxide) is used to treat waste water from a factory.

Which substance is removed by the lime?

A ammonia

B sodium chloride

C sodium hydroxide

D sulfuric acid

3 Which process is used to make lime (calcium oxide) from limestone (calcium carbonate)?

A chromatography

B electrolysis

C fractional distillation

D thermal decomposition

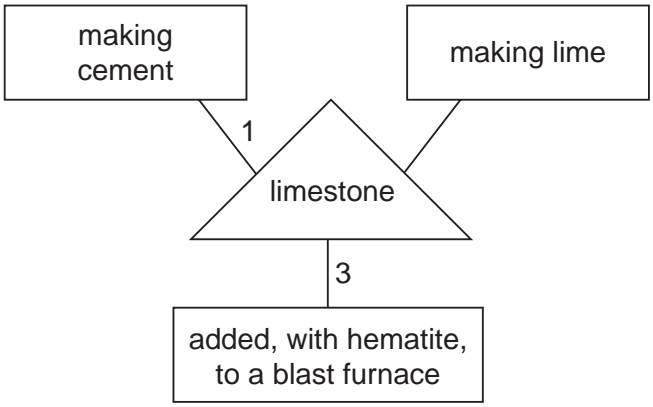

4 A student is asked to draw a diagram showing the uses of limestone.

Which numbered lines show a correct use of limestone?

A 1, 2

B 1 and 2 only

C 1 and 3 only

D 2 and 3 only

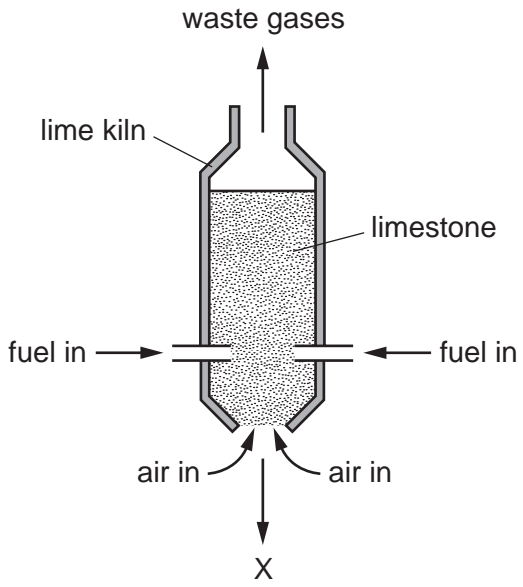

5 The diagram represents a lime kiln.

What leaves the furnace at X?

A calcium carbonate

B calcium hydroxide

C calcium oxide

D calcium sulfate

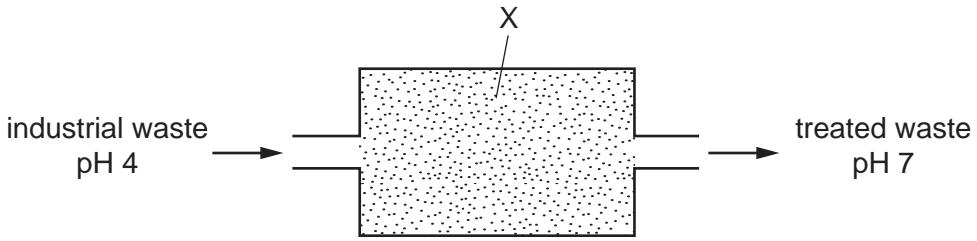

6 Substance X is used to treat industrial waste.

What is X and which type of reaction occurs during the treatment?

	X	type of reaction
A	calcium oxide (lime)	neutralisation
B	calcium oxide (lime)	redox
C	carbon	neutralisation
D	carbon	redox

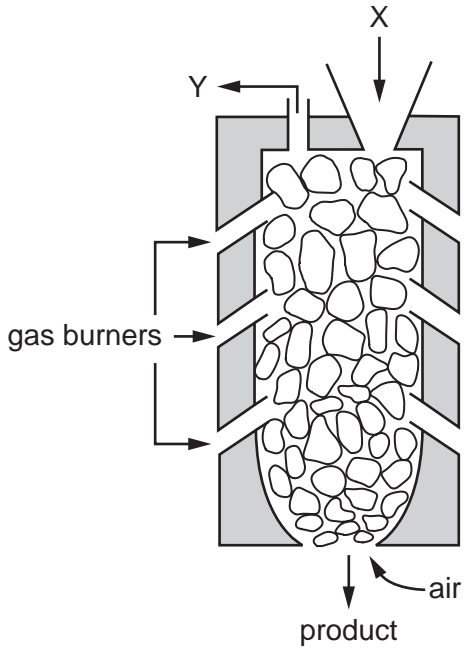

7 The diagram shows a kiln used to manufacture lime.

Which row identifies X and Y?

	X	Y
A	lime	carbon dioxide
B	lime	steam
C	limestone	carbon dioxide
D	limestone	steam

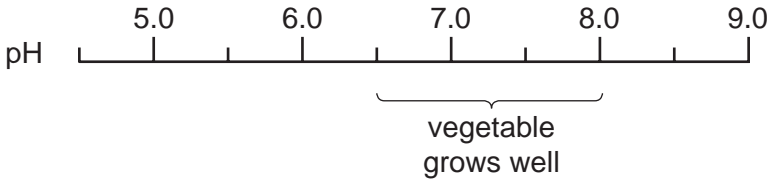

8 The diagram shows the soil pH range over which a vegetable grows well.

The pH of the soil to be used is 5.5.

Why is lime added to the soil before planting the vegetable?

A The lime acts as a catalyst.

B The lime changes the soil acidity.

C The lime is an indicator.

D The lime supplies nitrogen.

9 When compound X is heated, it changes colour from green to black. Compound Y is formed and a gas is given off which turns limewater milky.

What are X and Y?

	X	Y
A	calcium carbonate	calcium oxide
B	copper carbonate	carbon
C	copper carbonate	copper oxide
D	copper sulfate	copper oxide

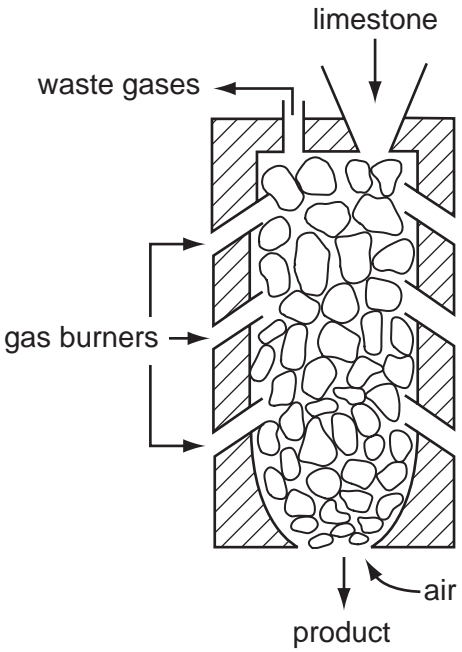

10 The diagram shows a kiln used to heat limestone.

What is the product and what waste gas is formed?

	product	gas
A	lime, CaO	carbon monoxide
B	lime, CaO	carbon dioxide
C	slaked lime, $Ca(OH)_2$	carbon monoxide
D	slaked lime, $Ca(OH)_2$	carbon dioxide

11 In which process is carbon dioxide **not** formed?

A burning of natural gas

B fermentation

C heating lime

D respiration

12 Which process does **not** produce carbon dioxide?

A fermentation

B respiration

C the production of lime from limestone

D the treatment of acidic soil with lime

13 Carbon dioxide is produced when dilute hydrochloric acid reacts with

A calcium sulfate.

B carbon.

C copper(II) carbonate.

D limewater.

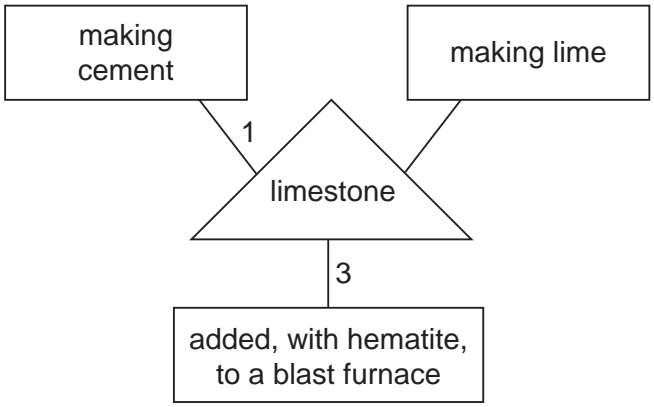

14 A student is asked to draw a diagram showing the uses of limestone.

Which numbered lines show a correct use of limestone?

A 1 and 2 only

B 1 and 3 only

C 2 and 3 only

D 1, 2

15 Two industrial processes that involve heating are

- extracting iron from its ore using a blast furnace,
- making lime.

In which of these processes is calcium carbonate used?

	extracting iron	making lime
A	✓	✓
B	✓	✗
C	✗	✓
D	✗	✗

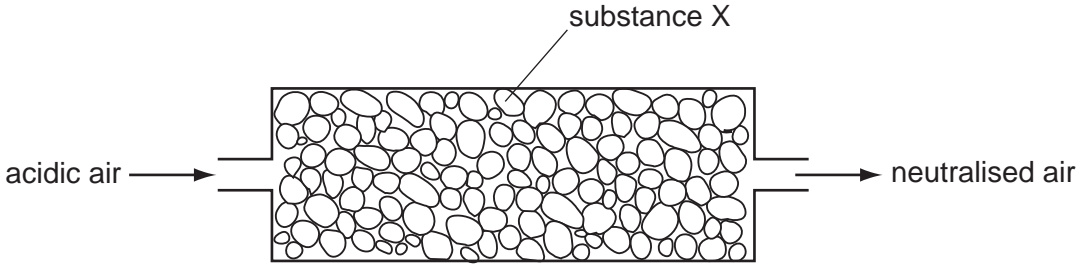

16 Air containing an acidic impurity was neutralised by passing it through a column containing substance X.

What is substance X?

A calcium oxide

B sand

C sodium chloride

D concentrated sulfuric acid